| Centre Number | | | | | | Candidate Number | | | | |
|---|---|---|---|---|---|---|---|---|---|---|
| Surname | | | | | | | | | | |
| Other Names | | | | | | | | | | |
| Candidate Signature | | | | | | | | | | |

General Certificate of Education
Advanced Level Examination
January 2010

# Mathematics MD02

**Unit Decision 2**

# Insert

**Instructions**
- Insert for use in **Questions 1, 5 and 6**.
- Fill in the boxes at the top of this page.
- Fasten this insert securely to your answer book at the end of the examination.

**Turn over for Figure 1**

**Figures 1 and 2 (for use in Question 1)**

**Figure 1**

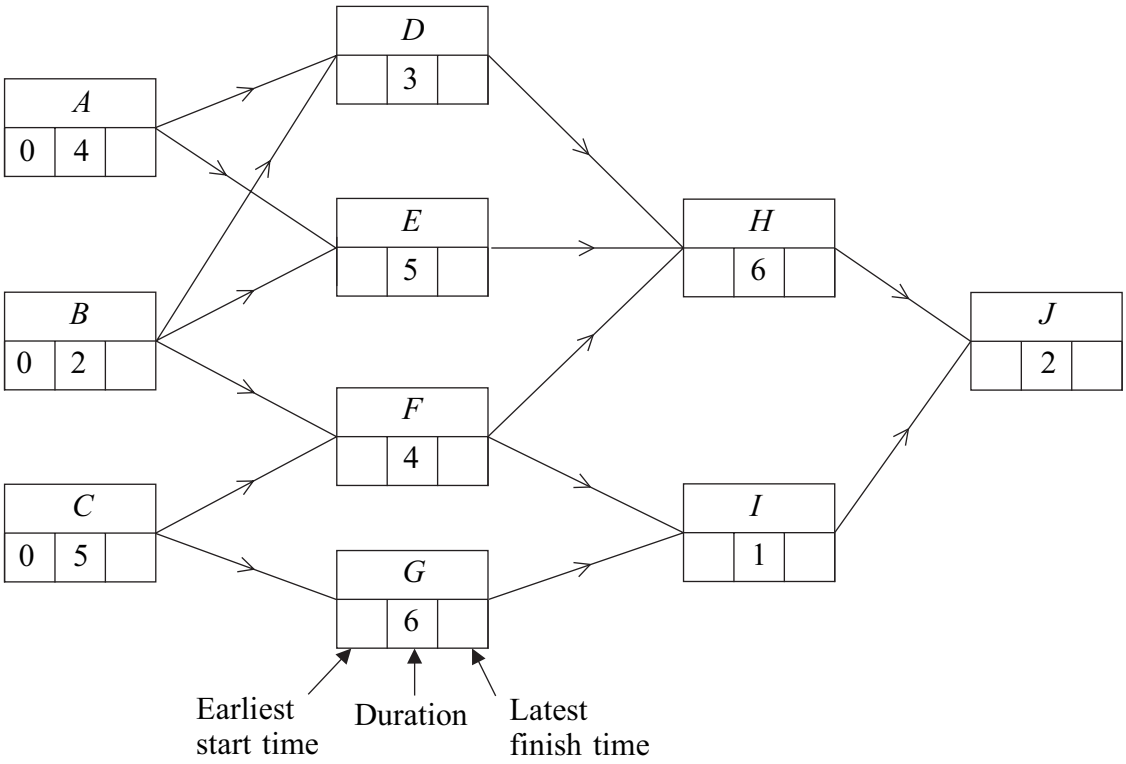


**Figure 2**

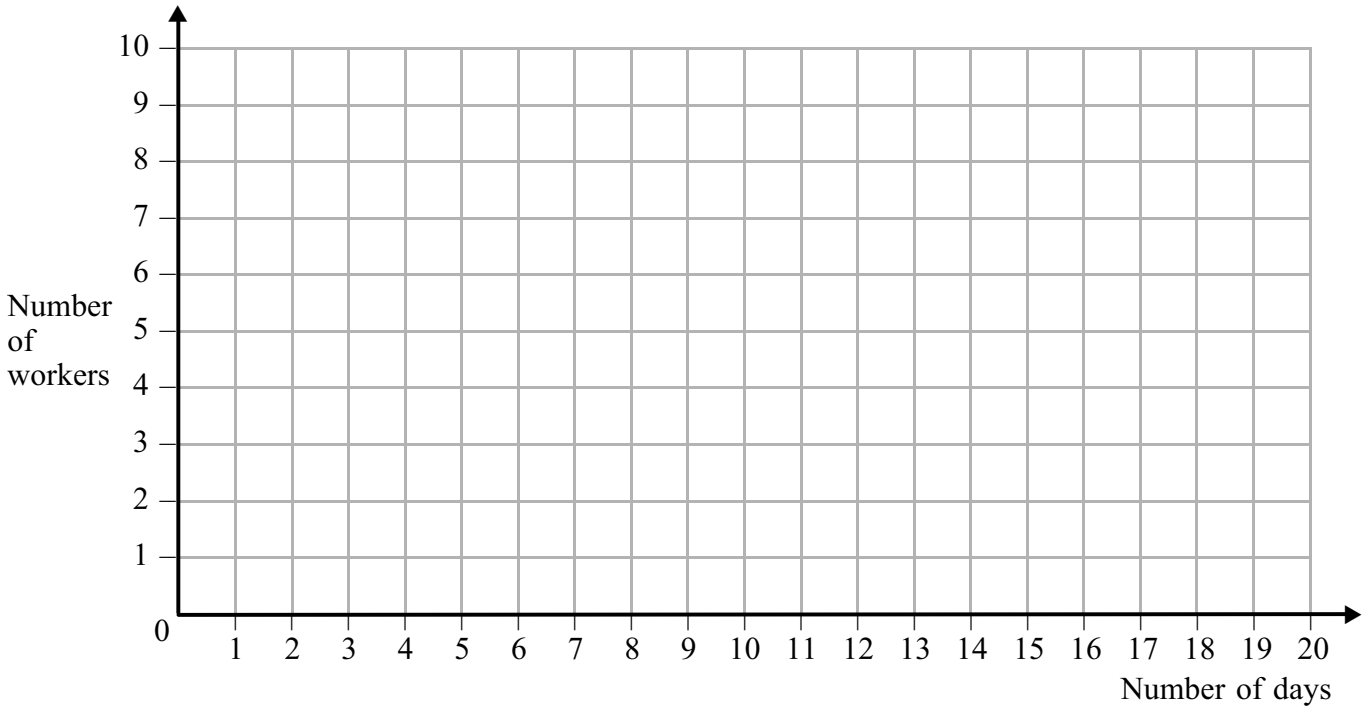

**Figure 3 (for use in Question 5)**

(*0* in the Action column is used to represent no projects.)

| Stage (month) | State (projects already done) | Action (project to do) | Calculation | Cost in thousands of pounds |
|---|---|---|---|---|
| August | *A*, *B*, *C* | *0* | | 0 |
| | *A*, *B* | *C* | | 14 |
| | *A*, *C* | *B* | | 10 |
| | *B*, *C* | *A* | | 16 |
| | | | | |
| July | *A*, *B* | *0* | $0 + 14$ | 14 |
| | | *C* | $15 + 0$ | 15 |
| | *A*, *C* | *0* | | |
| | | *B* | | |
| | *B*, *C* | *0* | | |
| | | *A* | | |
| | *A* | *B* | $12 + 14$ | 26 |
| | | *C* | | |
| | *B* | *A* | | |
| | | *C* | | |
| | *C* | *A* | | |
| | | *B* | | |
| | | | | |
| June | *A* | *0* | | |
| | | *B* | | |
| | | *C* | | |
| | | | | |
| | | | | |
| | | | | |
| | | | | |
| | | | | |
| | | | | |
| | | | | |
| | | | | |
| | | | | |
| | | | | |
| May | | | | |
| | | | | |
| | | | | |
| | | | | |

**Schedule**

| | May | June | July | August |
|---|---|---|---|---|
| **Project** | | | | |

**Turn over ▶**

## Figures 4, 5, 6 and 7 (for use in Question 6)

**Figure 4**

| Cut | | Value |
|---|---|---|
| $\{S\}$ | $\{A, B, C, T\}$ | 63 |
| $\{S, A\}$ | $\{B, C, T\}$ | |
| $\{S, B\}$ | $\{A, C, T\}$ | |
| $\{S, C\}$ | $\{A, B, T\}$ | 97 |
| $\{S, A, B\}$ | $\{C, T\}$ | 53 |
| $\{S, A, C\}$ | $\{B, T\}$ | 87 |
| $\{S, B, C\}$ | $\{A, T\}$ | |
| $\{S, A, B, C\}$ | $\{T\}$ | |

**Figure 5**

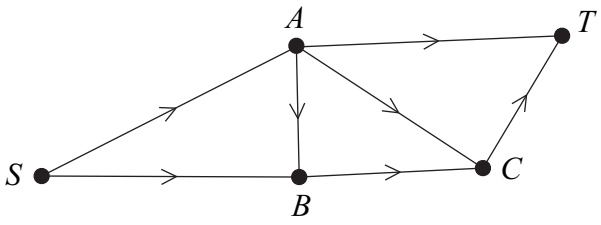


**Figure 6**

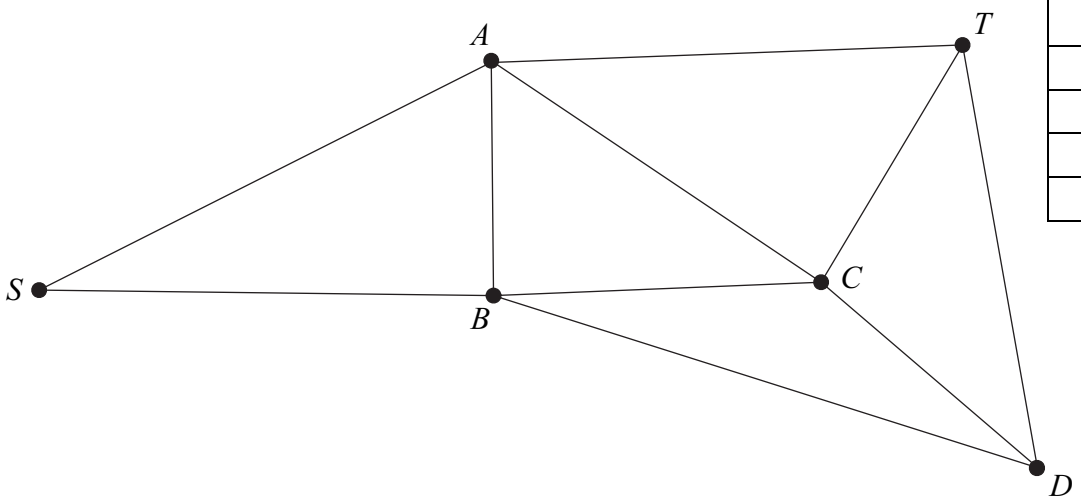


| Path | Additional flow |
|---|---|
| | |
| | |
| | |
| | |

**Figure 7**

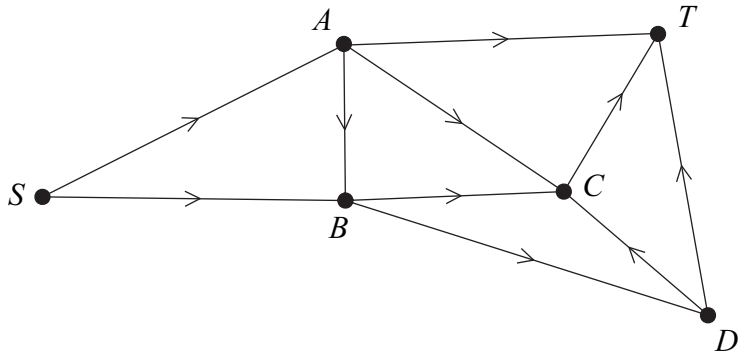


New maximum flow is _____

Copyright © 2010 AQA and its licensors. All rights reserved.